Glaucoma Visual Fields Work Book

Ms Tahmina Pearsall

Tahmina Pearsall
Your sight...Our vision

Question 1

What is the definition of glaucoma?

Question 2

Name 3 types of visual field tests

Question 3

Name 3 sources of artefact on a visual field

Question 4

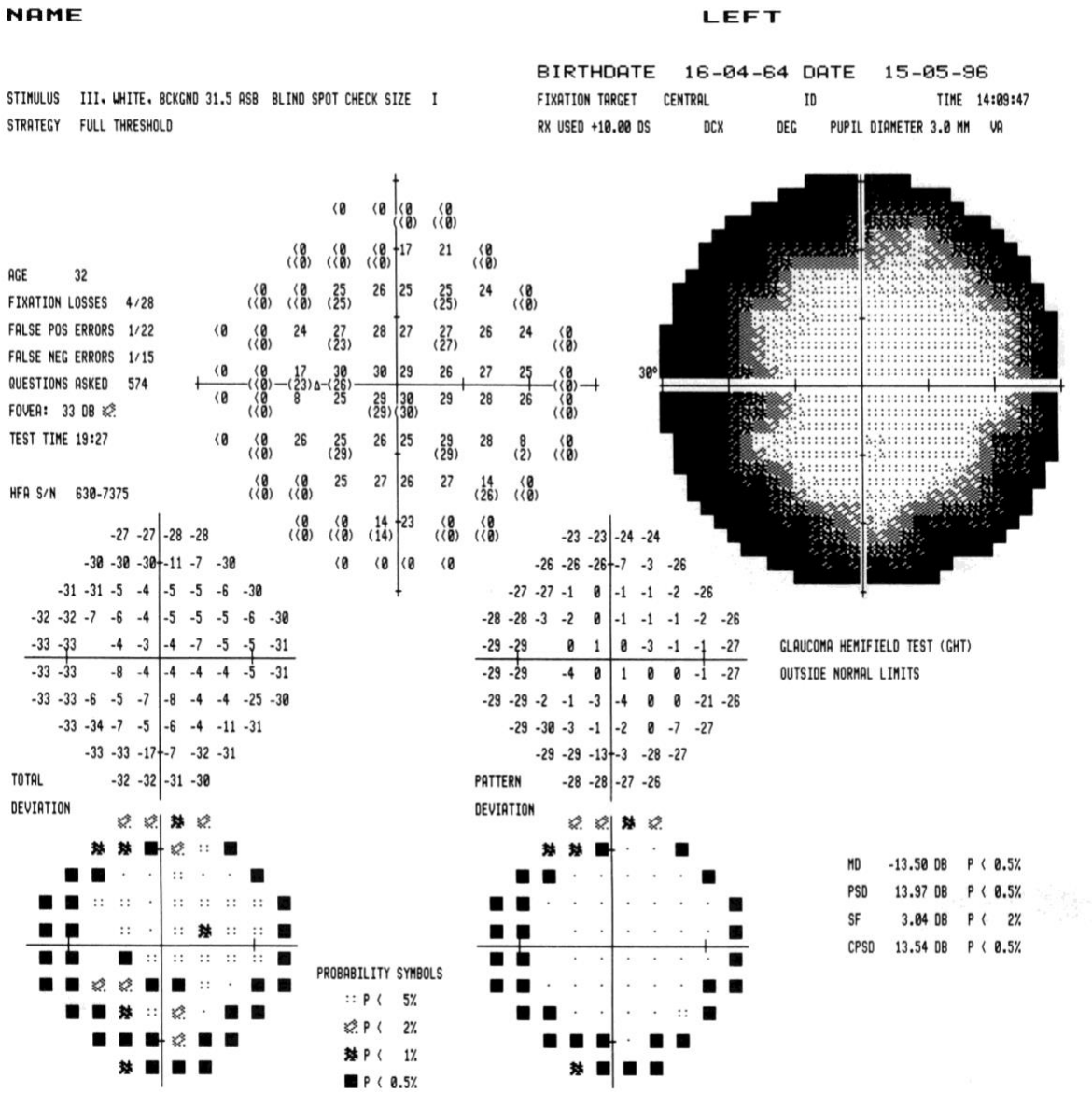

What are your thoughts on this visual field?

Question 5

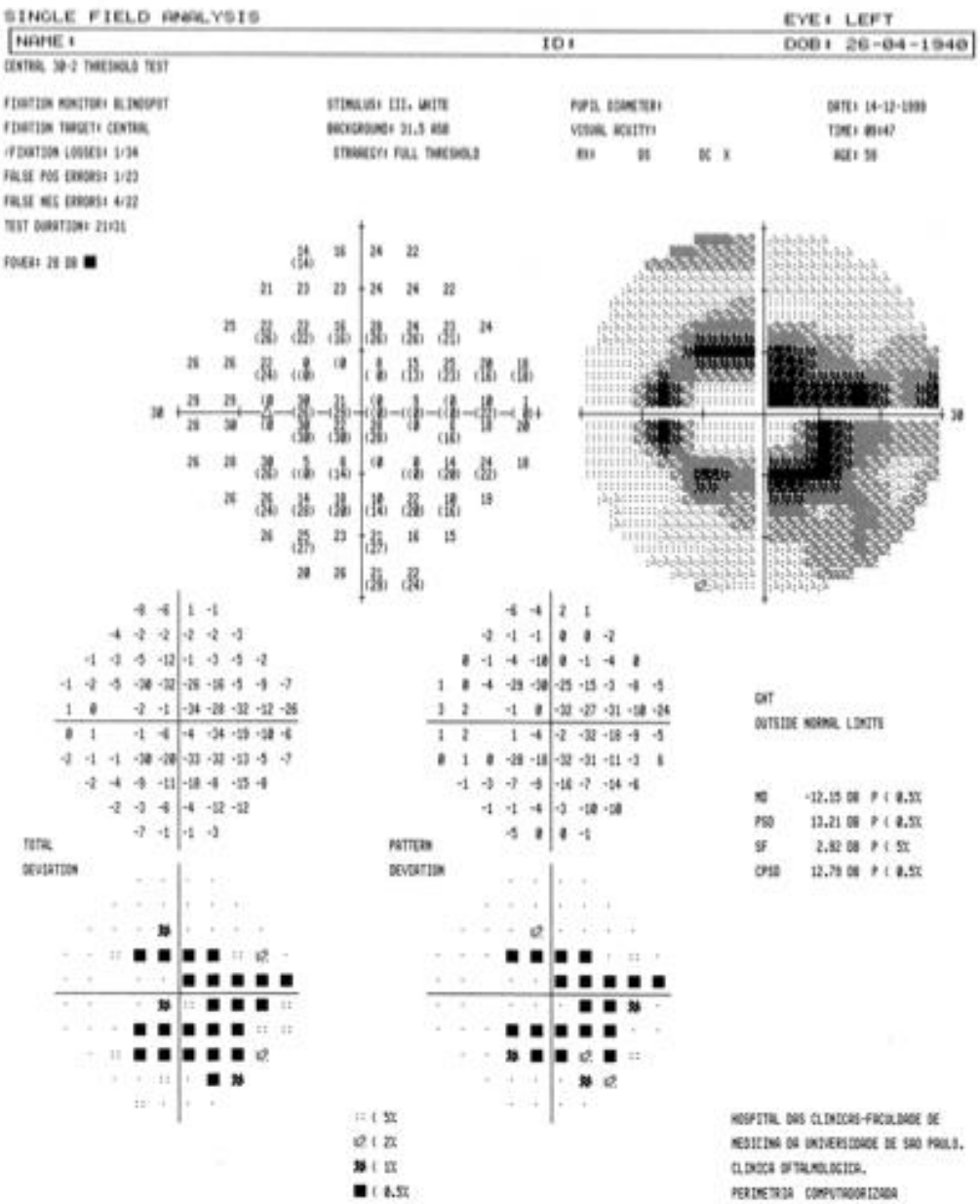

What are your thoughts on this visual field?

Question 6

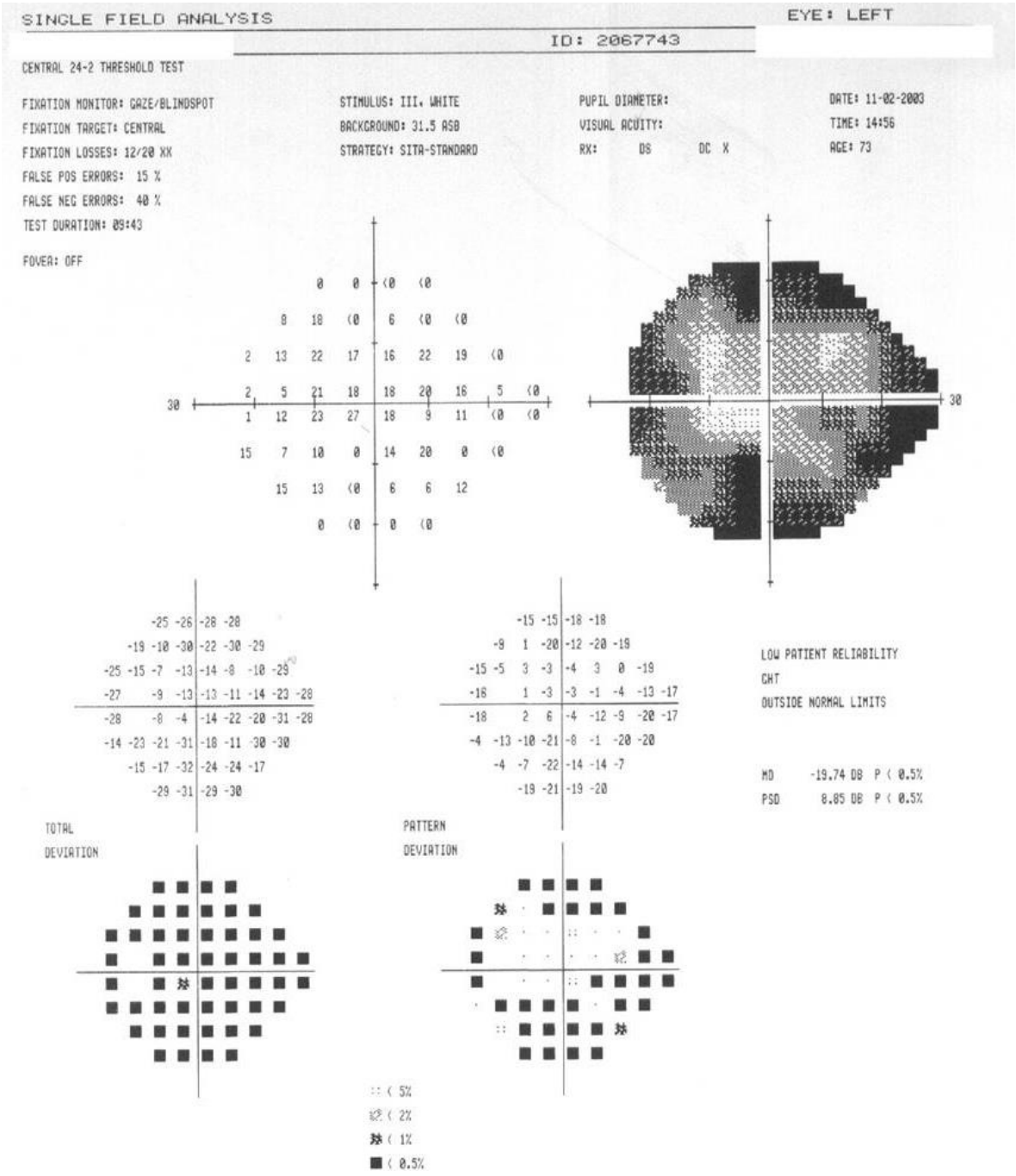

What are your thoughts on this visual field?

Question 7

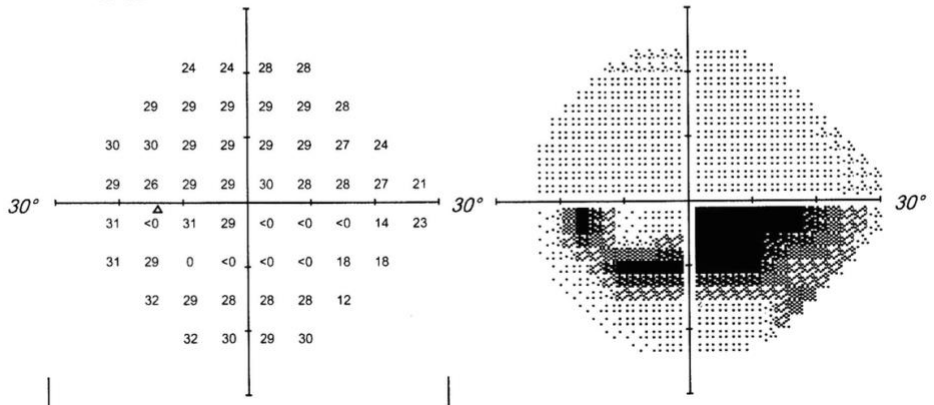

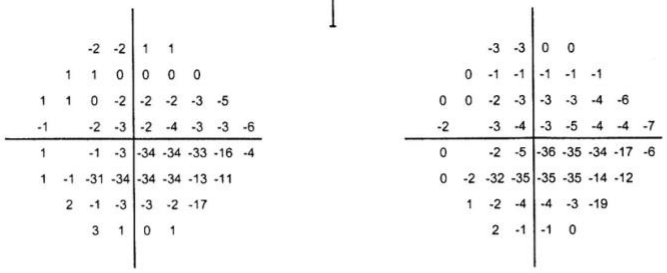

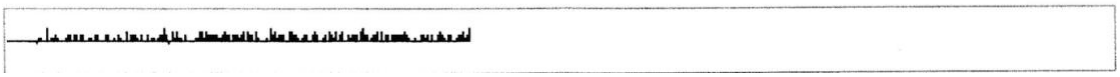

What data on this visual field test are important when you are interpreting them and why?

OS Single Field Analysis — Central 24-2 Threshold Test

Fixation Monitor:	Gaze/Blind Spot	Stimulus:	III, White	Date:	Feb 27, 2018
Fixation Target:	Central	Background:	31.5 asb	Time:	10:44 AM
Fixation Losses:	1/15	Strategy:	SITA-Fast	Age:	67
False POS Errors:	0%	Pupil Diameter:			
False NEG Errors:	7%	Visual Acuity:			
Test Duration:	06:24	Rx: +4.00 DS			
Fovea:	35 dB				

Total Deviation — Pattern Deviation

GHT: Outside Normal Limits

VFI: 76%

MD: -8.00 dB P < 0.5%

PSD: 13.11 dB P < 0.5%

:: P < 5%
P < 2%
P < 1%
■ P < 0.5%

Question 8

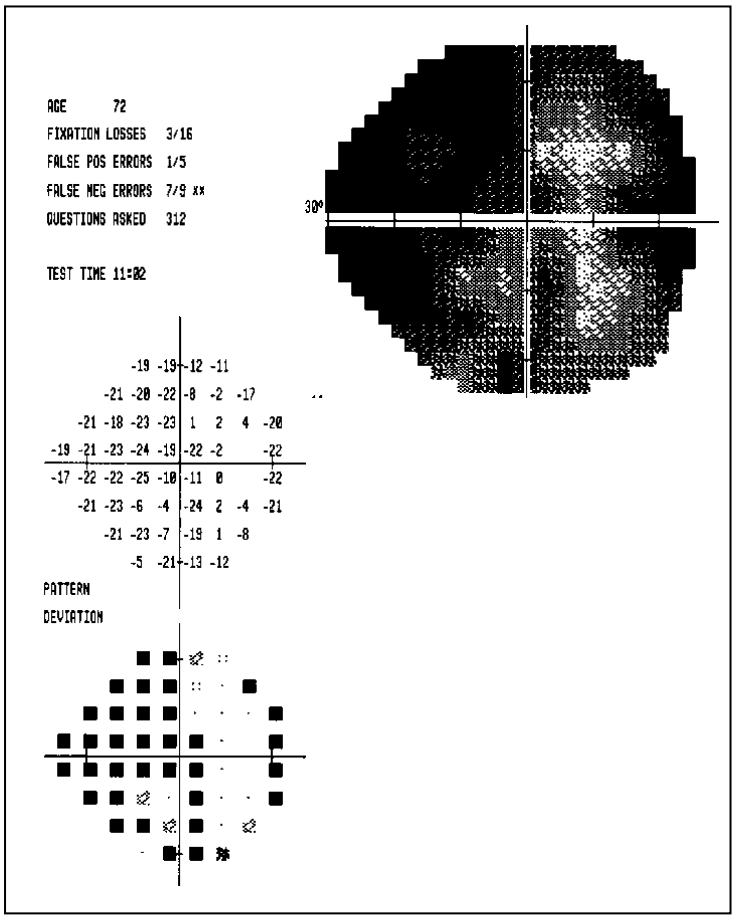

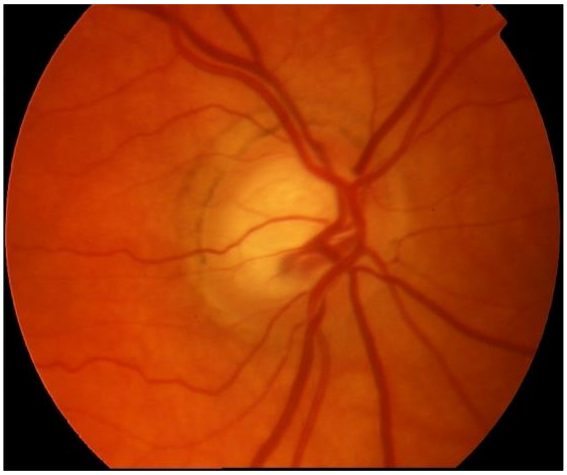

When you compare this visual field test with the optic nerve appearance what do you think?

Do they correspond?

Question 9

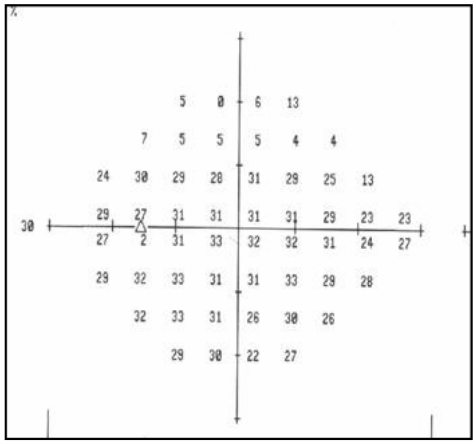

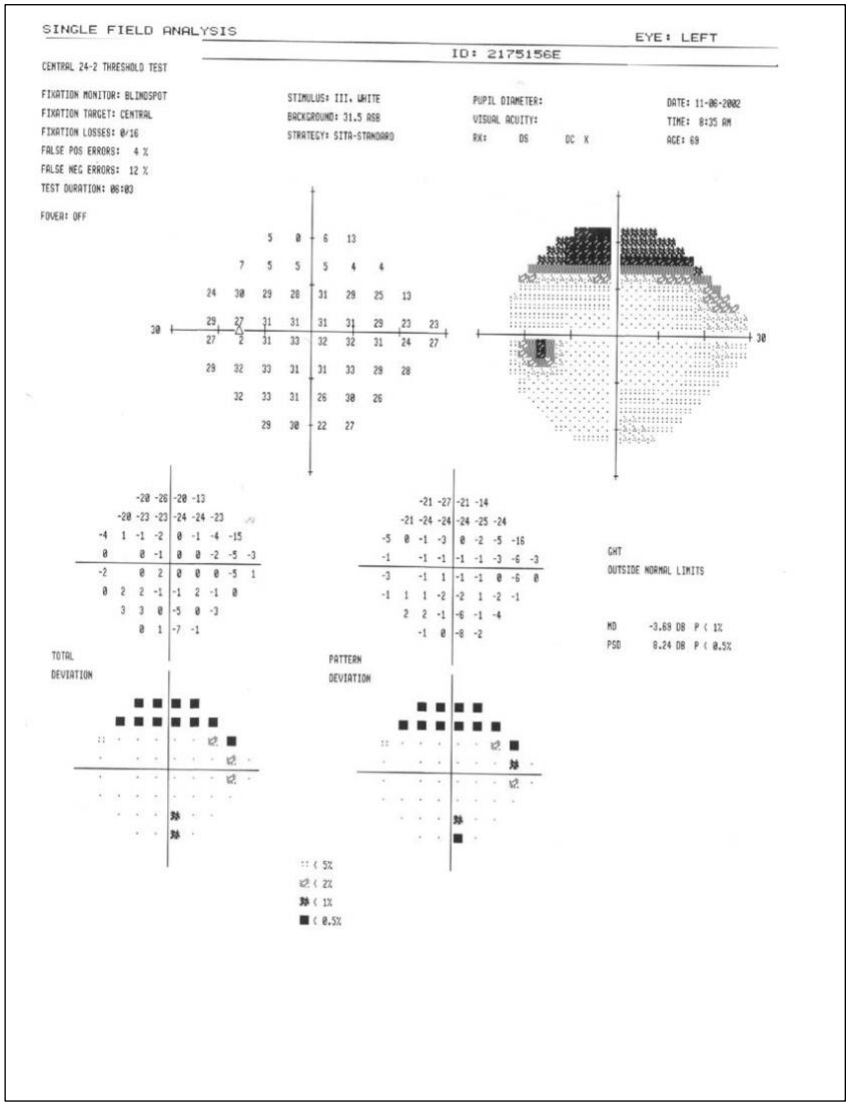

What are your comments on this superior visual field?

Question 10

What types of field defects would you expect in a glaucoma patient with this nerve appearance?

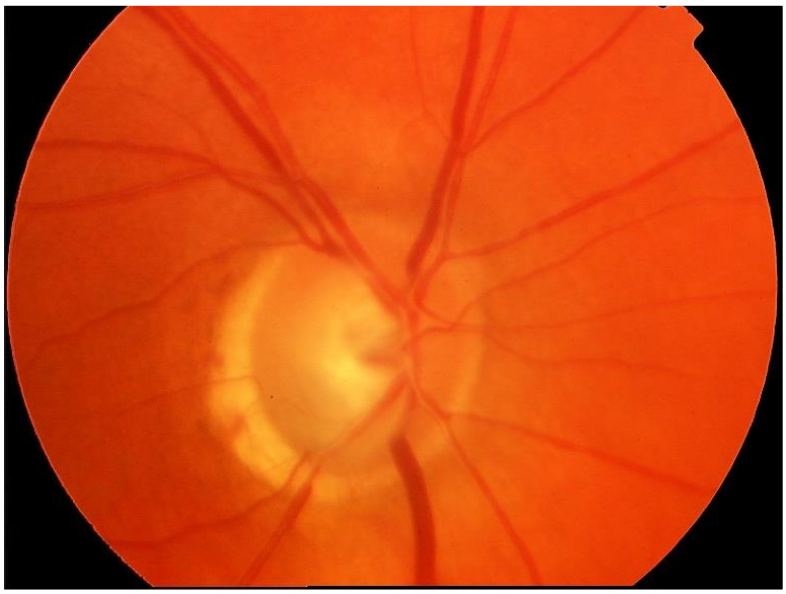

Describe the field defect and does it correspond?

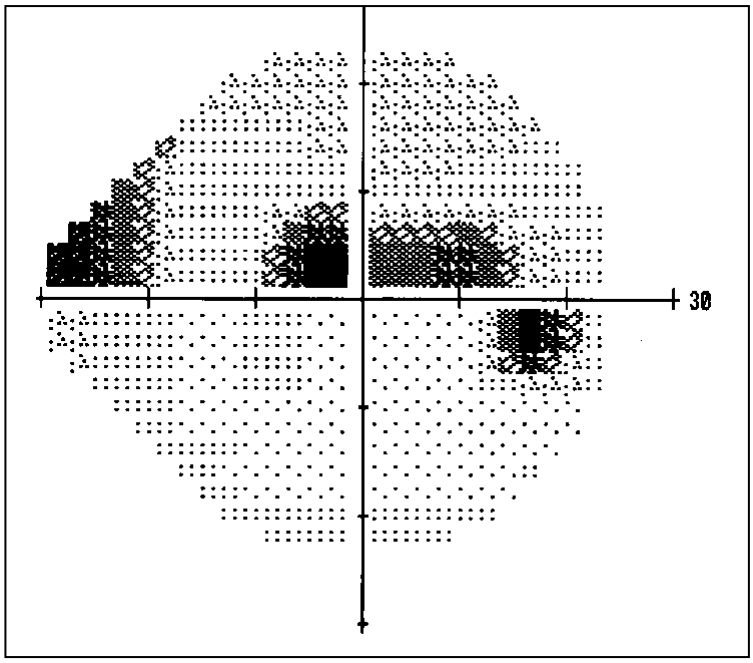

Question 11

a. **What percentage of the nerve fibres can you expect to lose before you see visual field defects?**

b. **How many visual tests are required before they become reliable?**

Question 12

What makes you suspect a neurological field?

Question 13

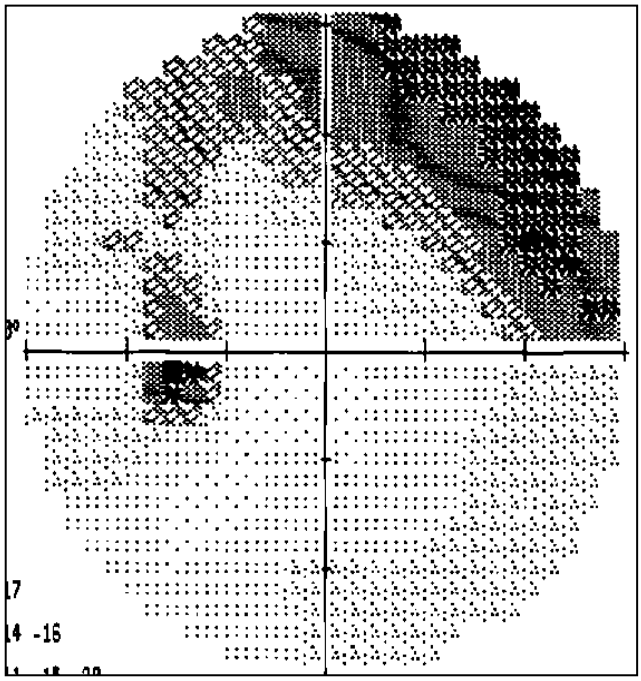

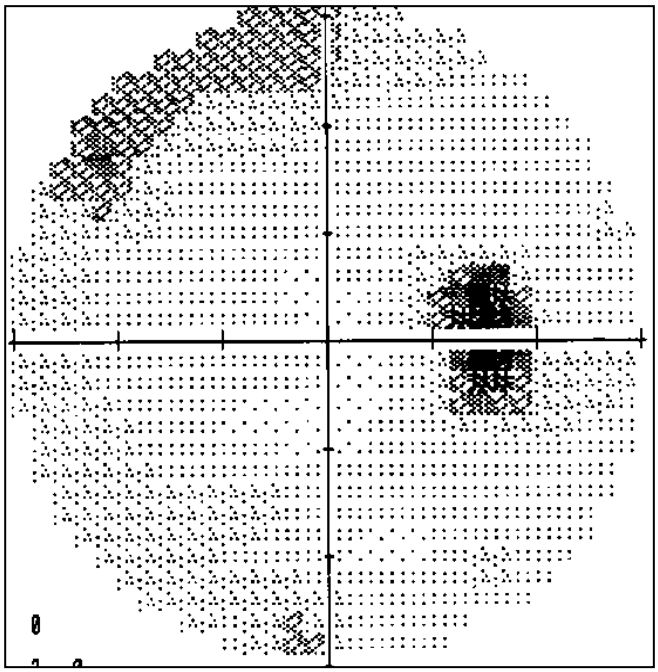

Does this patient have glaucoma?

Question 14

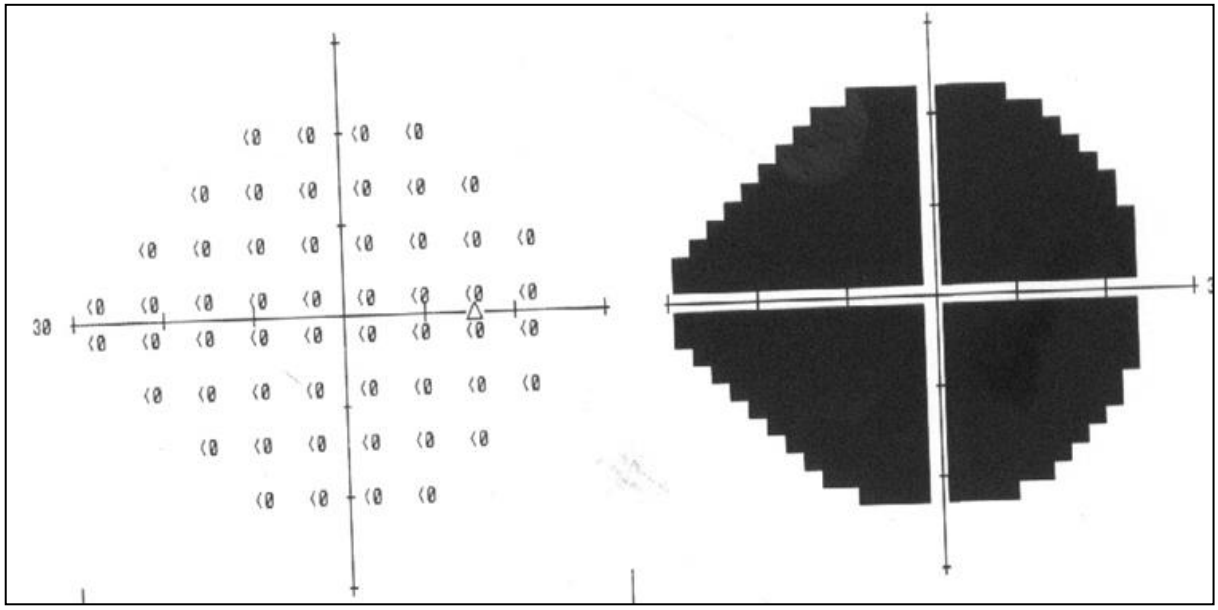

What has happened to this patient's visual field and why?